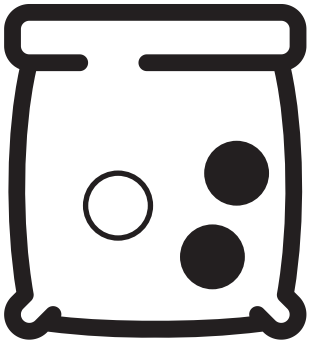

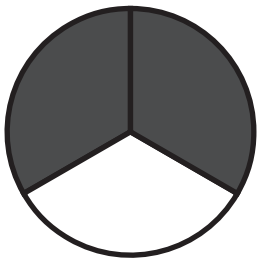

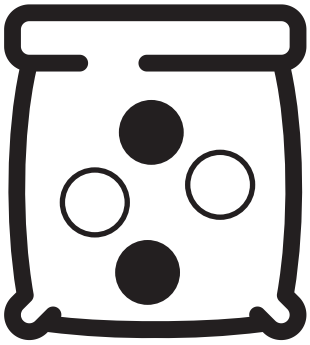

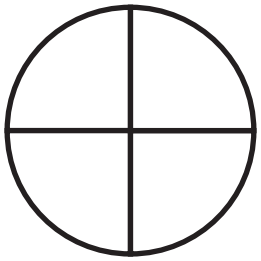

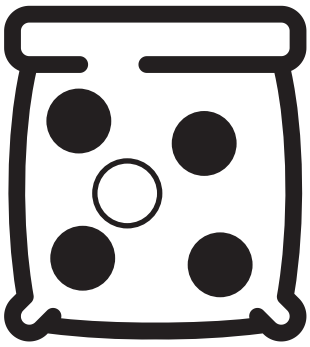

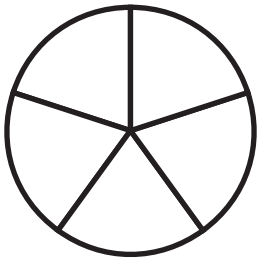

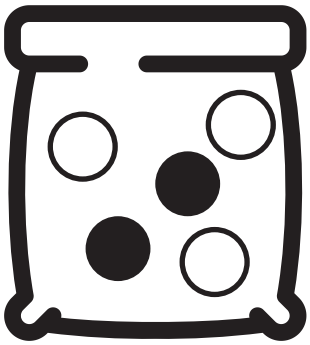

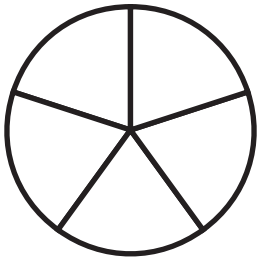

Completa i seguenti grafici a torta per descrivere l'urna. Le urne contengono palline bianche o nere.
Il primo esercizio è già stato svolto come esempio.

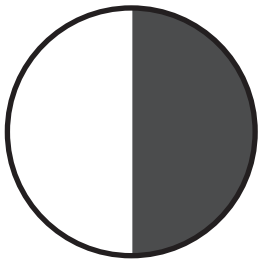

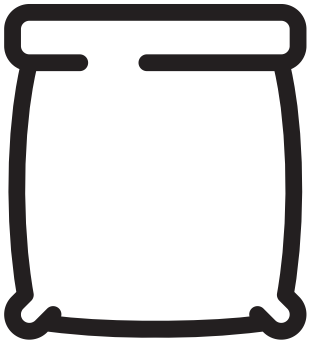

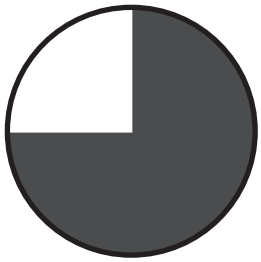

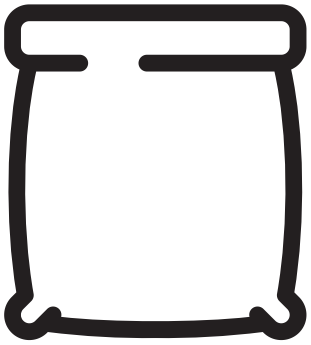

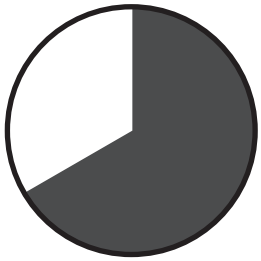

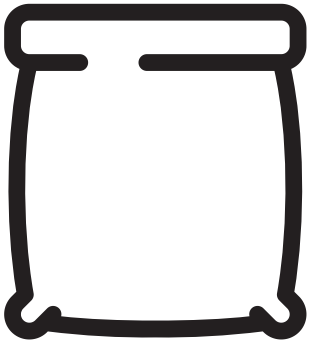

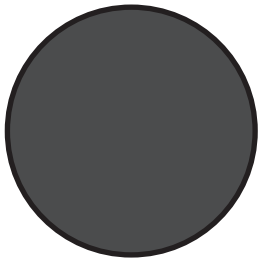

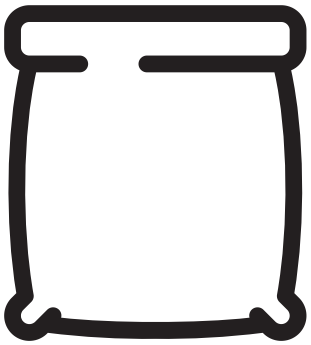

Completa le seguenti urne leggendo le informazioni dai grafici a torta.
In ogni esercizio la risposta non è unica