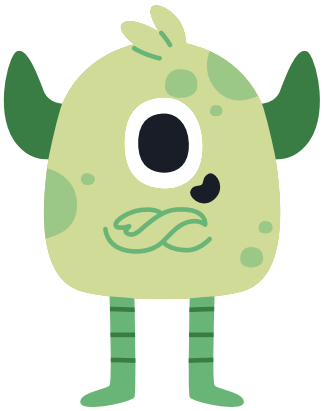

Scrivi il risultato di ogni processo.

(9) =

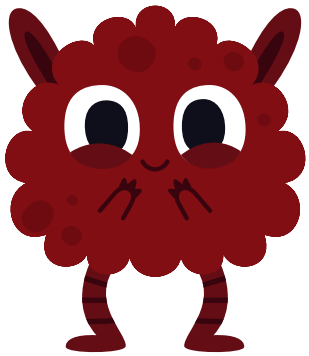

(10) =

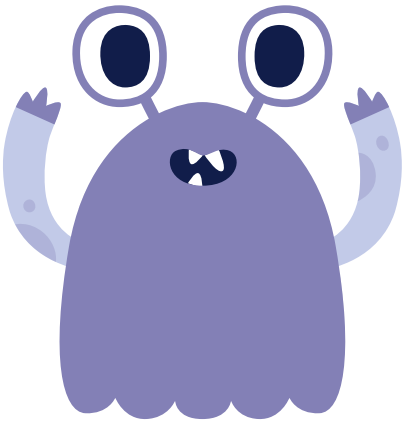

(2349) =

Scrivi il risultato di ogni processo.

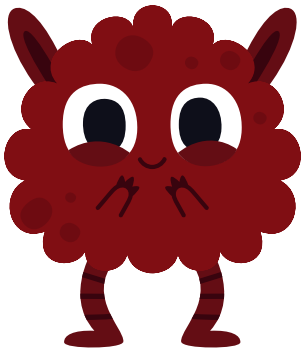 (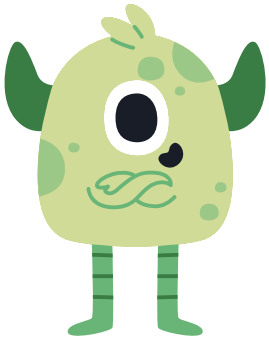 (9)) =

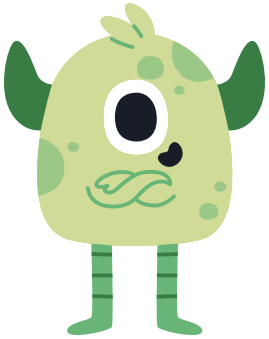 (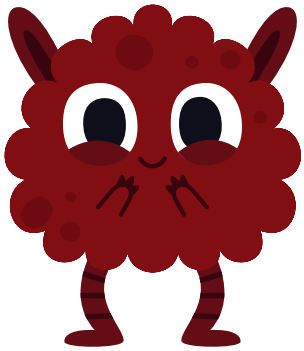 (9)) =

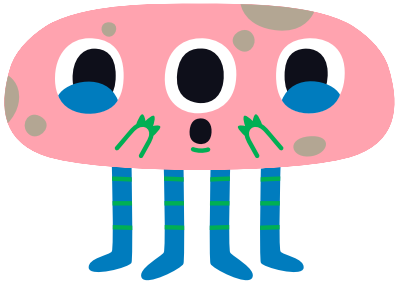 (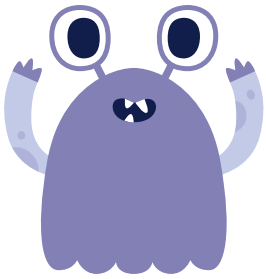 (23)) =